For more study material register here www.sahajadhyayan.in/register

SSC BOARD QUESTION PAPER
March 2022 – HISTORY & POLITICAL SCIENCE

Time : 2 hrs **Total : 40 marks**

Notes:
1. All the activities/questions are compulsory.
2. Figures to the right indicate full marks.
3. Question Nos. 1 to 5 are based on History and Question Nos. 6 to 9 are based on Political Science.
4. It is mandatory to write a complete statement as answer in Question Nos. 1(A) and 6.
5. In Question Nos. 2(A) and 8(B) the appropriate answers are expected to be written by pen only in the concept map.
6. The answers of Question No. 1(A) and (B) and Question No. 6 are repeated then only first attempted answer will be considered.

Q.1. (A) Choose the correct option from the given options and complete the sentences: **[3]**

1. The first English newspaper in India was started by _____.
(A) James Augustus Hickey
(B) Sir John Marshall
(C) Allen Hume
(D) Michel Foucault

2. The first Director General of the Archaeological Survey of India was _____.
(A) Alexander Cunninghum
(B) William Jones
(C) John Marshall
(D) Friedrich Max Muller

3. The first museum in India is _____ at Kolkata.
(A) Government Museum
(B) National Museum
(C) Chhatrapati Shivaji Maharaj Vastusangrahalay
(D) Indian Museum

Free Practice Question Papers for 8th, 9th, 10th, 11th, 12th, MHT-CET, NEET, JEE. Contact us: @SahajAdhyayan
Message us for last 5 years board question papers

Free Practice Question Papers for 8th, 9th, 10th, 11th, 12th, MHT-CET, NEET, JEE. Contact us: @SahajAdhyayan

(B) Identify the wrong pair in the following and rewrite it: [3]

1)

i	Benjamin Tudela	Spain
ii	Marco Polo	Italy
iii	Ibn Batuta	India
iv	Yuan Shwang	China

2)

i	Mallakhamb	Physical Exercise game
ii	Kabaddi	Outdoor games
iii	Ice Hocky	Adventurous games
iv	Atyapatya	Indoor games

3)

i	James Augustus Hickey	Bengal Gazette
ii	Balshastri Jambhekar	Darpan
iii	Bhau Mahajan	Dnyanoday
iv	Bal Gangadhar Tilak	Kesari

Q.2. (A) Complete the following concept chart/map (any two): [4]

1.

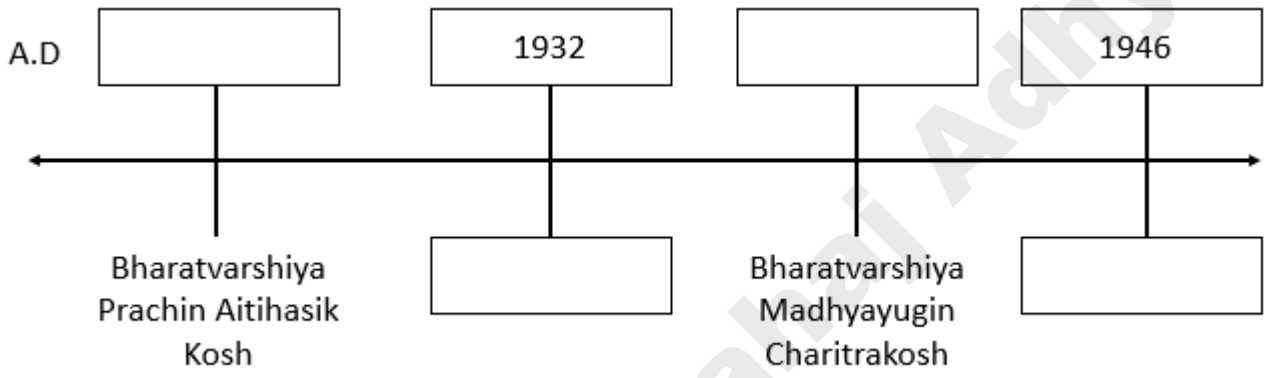

Complete the following timeline regarding Encyclopaedias related to History subject:

Message us for last 5 years board question papers

Free Practice Question Papers for 8th, 9th, 10th, 11th, 12th, MHT-CET, NEET, JEE. Contact us: @SahajAdhyayan

2.

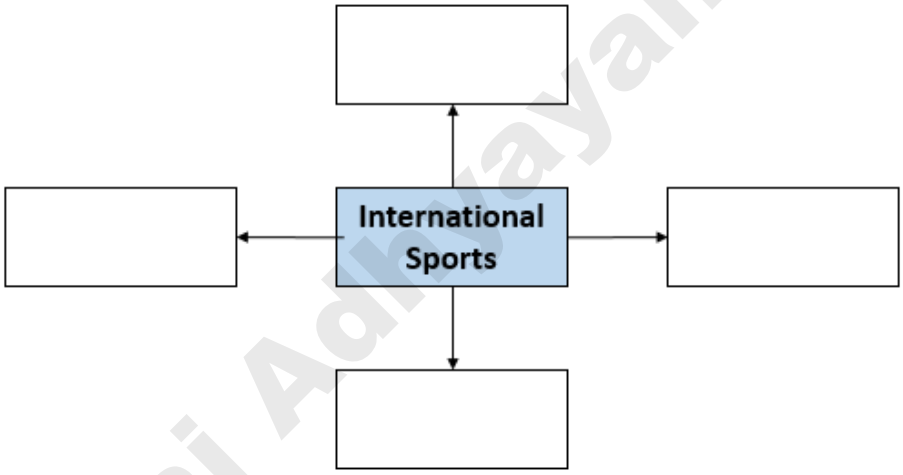

Complete the following concept chart:

3.

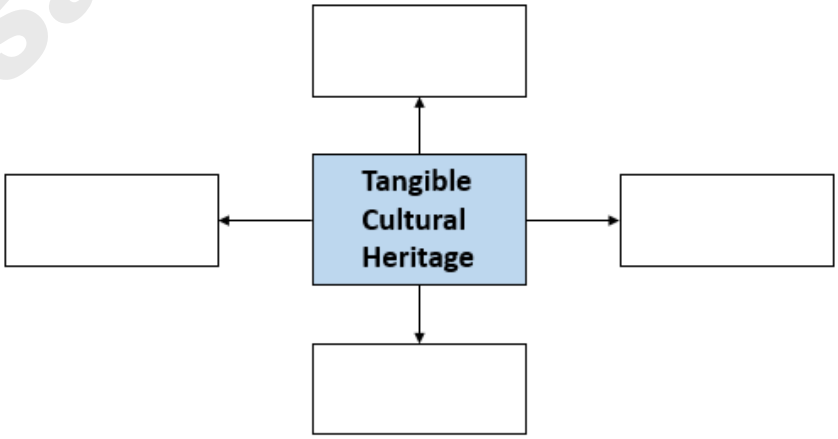

Complete the following concept map:

(B) Write short notes on (any two): [4]

1. Subaltern History
2. Voltaire
3. Louvre Museum

Q.3. Explain the following statements with reasons (any two): [4]

1. We must preserve our natural and cultural heritage.
2. Knowledge of history is essential for newspaper articles.
3. Toys can tell us about cultural history.
4. Running commentaries of cricket broadcasted by Bal. J. Pandit on Akashavani were entertaining.

Message us for last 5 years board question papers

Free Practice Question Papers for 8th, 9th, 10th, 11th, 12th, MHT-CET, NEET, JEE. Contact us: @SahajAdhyayan

Q.4. Read the following extract and answer the questions below: [4]

Sohagaura Copper-plate: The copper-plate was found at Sohagaura (District Gorakhpur, Uttar Pradesh).
It is supposed to be from the Mauryan period. The inscription on it is in Brahmi script. The symbols known as 'Tree-in-railing' and 'Mountain' at the beginning of the inscription also occur on punch marked coins. Another symbol which looks like a structure erected on four pillars is supposed to be indicative of a granary. The inscription records a royal order that the grains stored in the granary should be distributed carefully. It is supposed to be suggestive of precautions taken in the times of a famine.

1. Where was the Sohagaura Copper-plate found? (1)
2. In which script is Sohagaura Copper-plate? (1)
3. Explain the importance of Sohagaura Copper-plate at the source of History. (2)

Q.5. Answer the following questions in detail (any two): [6]
1. How can we correlate Applied History with our present?
2. Write in detail 'History of Akashwani'.
3. Explain the difference between outdoor and indoor games.
4. What are the professional opportunities in the Tourism and Hospitality industry available to History students?

Q.6. Choose the correct option from the given options and complete the statements: [2]
1. The essence of democracy is _____
(A) Universal Adult Franchise
(B) Decentralization of power
(C) Policy of reservation of seats
(D) Judicial decisions

2. In the pre-independence period _____ tribe from Orissa revolted against the Britishrule.
(A) Koli (B) Gond
(C) Bhilla (D) Ramoshi

Message us for last 5 years board question papers

Free Practice Question Papers for 8th, 9th, 10th, 11th, 12th, MHT-CET, NEET, JEE. Contact us: @SahajAdhyayan

Q.7. State whether the following statements are true or false. Give reasons for your answers (any two): [4]

1. The judgements of court on various subjects have made the political process in India more mature.
2. The State Government decides as to when and in how many stages the elections would be held in a particular state.
3. Consumer movement came into existence.

Q.8. (A) Write the following concept (any one): [2]

1. Multiparty system.
2. Water revolution.

(B) Do as directed (any one): [2]

1.

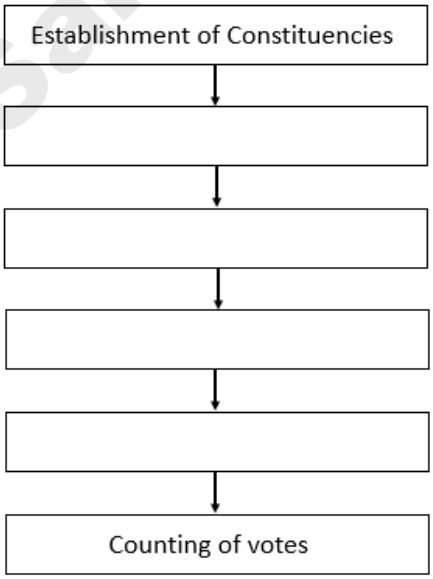

Complete the following flow chart:

Process of Elections:

2.

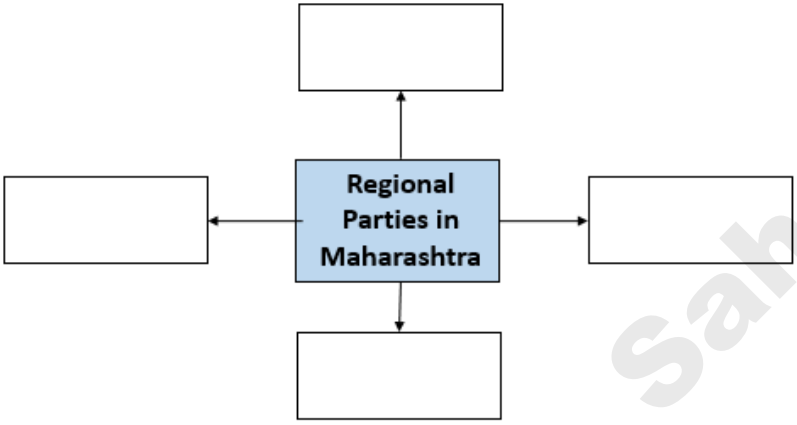

Complete the following concept diagram

Message us for last 5 years board question papers

Contact us: @SahajAdhyayan
Free Practice Question Papers for 8th, 9th, 10th, 11th, 12th, MHT-CET, NEET, JEE.

Q.9. Answer in brief (any one): **[2]**

1. Which decisions of the court has resulted in protection of honour and dignity of women?
2. Why movements need a strong leadership?

Subscribe to our youtube channel for more study material.

Sahaj Adhyayan

YouTube (मराठी माध्यम): www.youtube.com/sahajadhyayan

YouTube (Semi/English Medium):
https://www.youtube.com/SahajAdhyayanSemiEnglish

Instagram: www.instagram.com/sahajadhyayan

Facebook: www.facebook.com/sahajadhyayan

WhatsApp: **8552892890** (save as **Sahaj Adhyayan)** (message only)

Website: **www.sahajadhyayan.in**

Install our educational android app from play store:
https://play.google.com/store/apps/details?id=com.app.sahaj_adhyayan

Class 5 - https://sahajadhyayan.in/class5/

Class 6 - https://sahajadhyayan.in/class6/

Class 7 - https://sahajadhyayan.in/class7/

Class 8 - https://sahajadhyayan.in/class8/

Message us for last 5 years board question papers

Free Practice Question Papers for 8th, 9th, 10th, 11th, 12th, MHT-CET, NEET, JEE. Contact us: @SahajAdhyayan

Class 9 - https://sahajadhyayan.in/class9/

Class 10 - https://sahajadhyayan.in/class10/

Class 11 - https://sahajadhyayan.in/class11/

Class 12, MHT-CET; JEE, NEET - https://sahajadhyayan.in/class12/

Sahaj Adhyayan

Message us for last 5 years board question papers